method maths

interactive practice papers

BOOSTER WORKBOOK

Statistics S2c

Solve comparison and difference problems using pictograms and other charts

For more interactive questions on this topic visit
www.methodmaths.com

1 A shop sells different kinds of greeting cards.

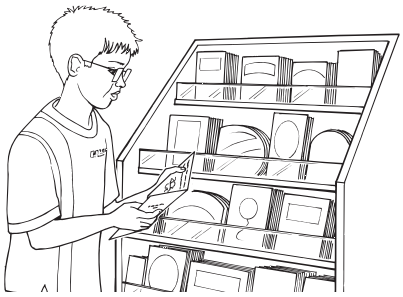

This pictogram shows how many they sold in a week.

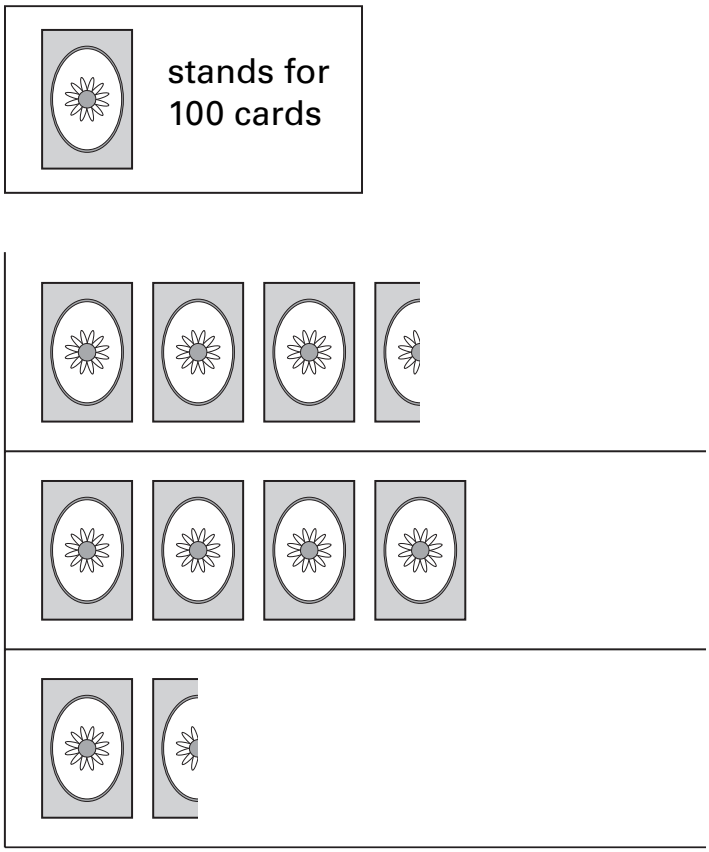

Estimate how many Birthday cards were sold.

1 mark

Estimate how many more Thank You cards than Get Well cards were sold.

1 mark

2

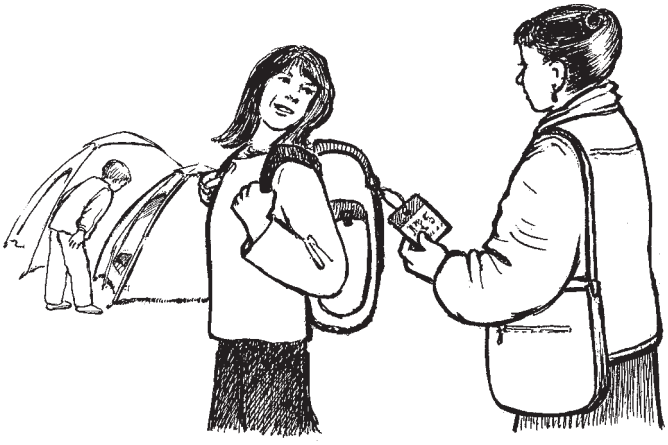

A camping shop sells **tents**, **sleeping bags** and **backpacks**.

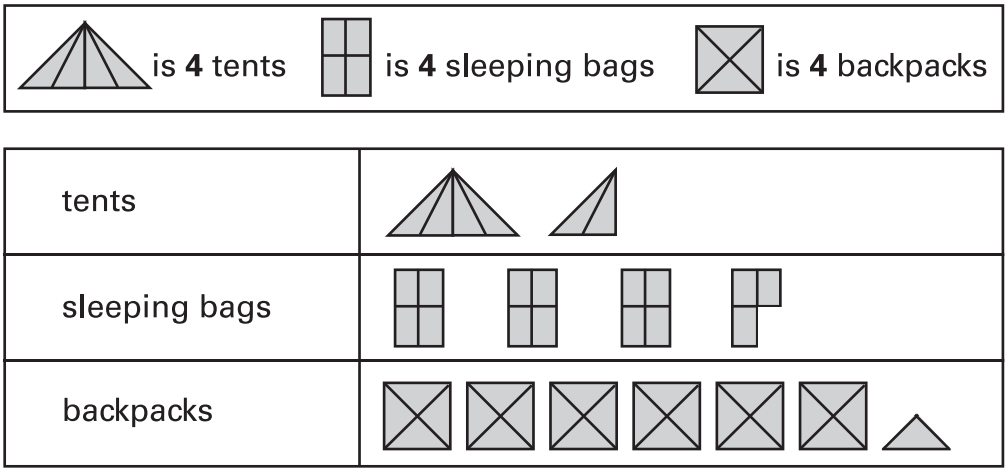

This chart shows how many of each they sold in June.

Items sold in June

The shop had **20** sleeping bags at the **beginning of June.**

How many of these sleeping bags did the shop have left at the **end of June**?

1 mark

In **July**, the shop sold **three times as many tents** as in June.

How many tents did the shop sell in **July**?

1 mark

3 Class 6 launched some balloons at a school fete.

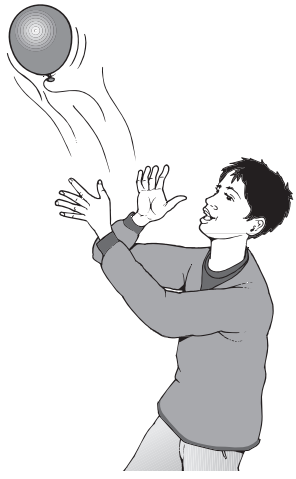

This diagram shows how far some of the balloons travelled.

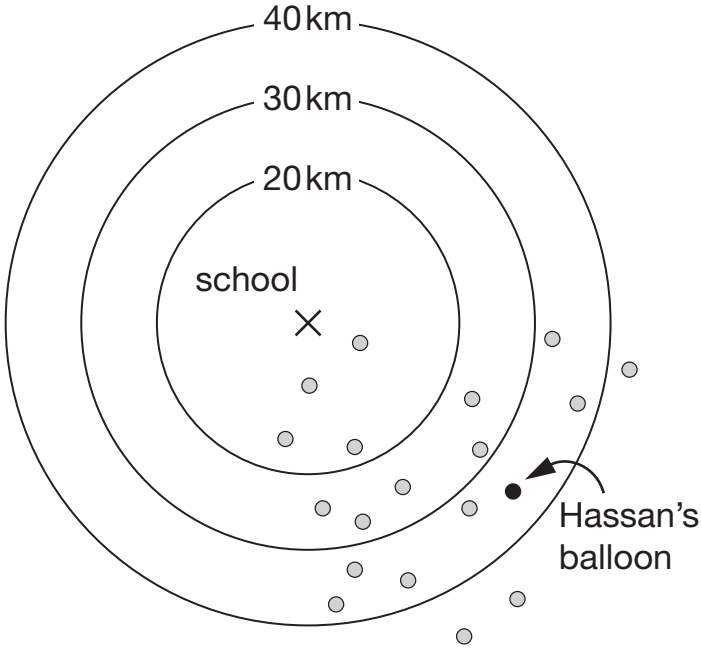

How many balloons on the diagram travelled between 20 km and 30 km?

1 mark

Estimate how far Hassan's balloon travelled.

km

1 mark